NABBUNGA FOUNTAIN OF EDUCATION DAY AND BOARDING PRIMARY SCHOOL,

DEZ JUNIOR SCHOOL, ST. MARY'S IMMACULATE VILLA P/S, ST. THEREZA BWANDA P/S, ACT JUNIOR SCHOOL, ST. ANDREWS MATALE HILL P/S, AND ST. AGNES NSAMBYA PRIMARY SCHOOL

PRE-P.L.E JOINT EXAMINATION 2022

SUBJECT : INTEGRATED SCIENCE
DURATION : 2 HOURS 15 MINUTES

	EMIS NO.						PERSONAL		
Index No. :									

Candidate's Name : .....

Candidate's Signature : .....

District Name : .....

DO NOT OPEN THIS BOOKLET UNTIL YOU ARE TOLD TO DO SO.

Read the following instructions carefully:

1. This paper has **two** sections: **A** and **B**.
2. Section **A** has 40 questions (40 marks)
   Section **B** has 15 questions (60 marks)
3. Answer all questions. All questions to both Sections **A** and **B** must be written in the spaces provided.
4. All answers must be written using a blue or black ball-point pen or fountain pen.
5. Unnecessary changes of work may lead to **loss** of marks. All diagrams must be drawn in pencil.
6. Any handwriting that cannot easily be read may lead to **loss of marks.**
7. Do **not** fill anything in the boxes indicated: **"For Examiners' Use Only"**

FOR EXAMINERS' USE ONLY		
Qn. No.	**MARKS**	**EXRS' IN.**
1 – 20		
21 – 30		
31 – 50		
51 – 53		
54 – 55		

SECTION A:

1. Which type of soil is the best for crop growing?

_____

2. Name one exotic dairy breeds of cattle commonly kept in Uganda.

_____

3. Under which group of living things do the lions belong?

_____

4. How do the plants benefit from animals?

_____

5. Which drug is got from fungi that is used to treat bacterial diseases?

_____

6. Why is it advisable for pregnant mothers to eat food rich in proteins?

_____

7. How is a physical change different from a chemical change?

_____

8. Name one source of direction current electricity (D.C).

_____

The diagrams S and R show eggs of amphibians. Use them to answer questions that follow.

Embryos

9. Which amphibians lay eggs drawn in diagram s?

_____

10. How useful is the part labeled K to the embryos shown above?

_____

11. Apart from using cubic units, name any other unit that can be used to measure volume.

_____

12. Why is it very dangerous to set up apiary near a market?

_____

13. What role does the government play in the immunization campaign?

_____

14. Which apparatus do the tailors use to measure the size of one's waist?

_____

15. What element of primary health care checks on the population of a country?

_____

16. A lever has its pivot between the load and the effort. Under which group of levers does it belong?

_____

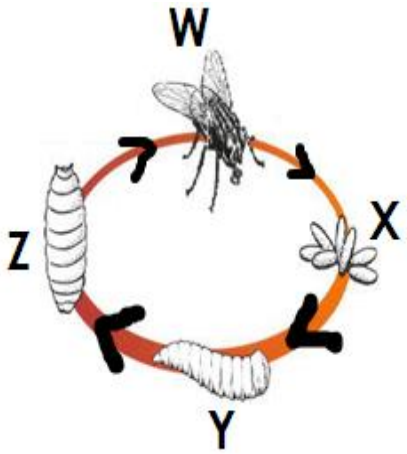

<u>The diagram below shows a life cycle of a housefly. Use it to answer questions 17 and 18.</u>

17. Name one disease that can be spread the above insect to man.

_____

_____

18. How can the vector be controlled at stage marked W?

_____

_____

19. Which type of alcohol is poisonous to people?

_____

20. Why is filtered water not good to be drunk before boiling it?

_____

21. Name the blood cells that defend the body against germ infection.

_____

22. How does paddock grazing control ticks in cattle management?

_____

23. How is the uncontrolled cutting of trees affect climate of an area?

_____

24. Name one primary sex characteristic in girls.

_____

25. Which part of the fish helps it to detect vibration?

_____

26. What name is given to the tubular structures that act as excretory osmoregulatory organ of some insects?

_____

27. Why should the vulnerable people be given special feeding?

_____

28. Name one practice done by people to protect themselves from getting infected with round worms.

_____

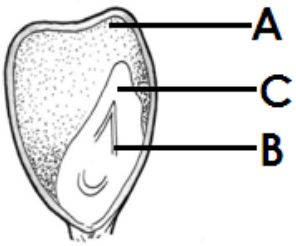

<u>The diagram below sows a maize seed. Use it to answer questions that follow.</u>

29. How is part A similar to the cotyledon of a bean seed?

_____

30. State one effect of pests on root crops.

_____

31. Why is an ordinary thermometer not suitable for use to measure body temperature?

_____

32. What role does the barometer play on a weather station?

_____

33. State one use of essential drugs to the community.

_____

34. Name one by-product of respiration.

_____

35. How s the synovial fluid at the joint similar to the oil machines?

_____

36. How is the web on the foot of a duck useful to the bird?

_____

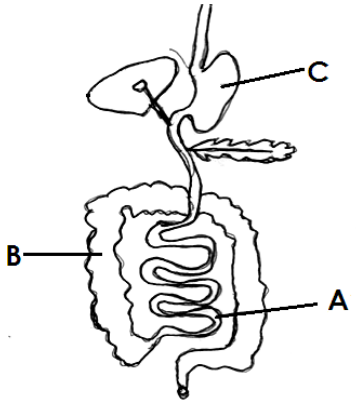

37. Name part of the digestive system marked C.

_____

38. State one substance that is absorbed through B.

_____

_____

39. Imagine you were a father why would you try very hard to avoid extended family.

_____

40. Apart from producing progesterone hormone, state any other use of the ovary in man.

_____

SECTION B

41. a) Name one foreign breed of rabbits kept in Uganda.

_____

b) Why do some farmers in urban areas prefer keeping rabbits to other bigger animals like cattle?

_____

c) State one factor you can consider when choosing a good rabbit to rear.

_____

d) Which diseases of rabbits show the following signs; **rough far, diarrhea with blood**?

_____

42. a) Which substances are responsible for chemical digestion in humans?

_____

b) Name one organ of the digestive system which is not part of the alimentary canal.

_____

c) How is the saliva in the mouth similar to the synovial fluid in function?

_____

43.

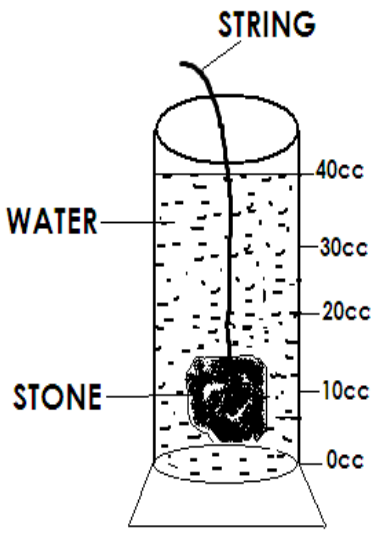

<u>A primary five class in Kakembe Primary School performed the experiment below. Study it and use it to answer questions that follow.</u>

a) Name the container that is holding the water.

_____

b) What was the level of the water when it had the stone inside?

_____

c) How much water was used in the experiment if the stone has a volume of 10cc?

_____

_____

d) Why is the stone regarded as an irregular object?

_____

44. a) Name one immunisable water borne disease that affects the skeletal system.

_____

b) How does cholera cause death of the infected person?

_____

c) Of what importance is the ORS during the treatments of cholera?

_____

c) How does the putting of faeces in a latrine control water borne diseases?

_____

45. a) Name one class of plants.

_____

b) A P.6 class in Kyebambe P/S observed the following characteristics on a plant: net veined leaves, tap root system, woody stem. Under which

group of flowering plants does this plant belong?

_____

c) How does plant that use self dispersal disperse their seeds?

_____

d) State one advantage of seed dispersal.

_____

46.

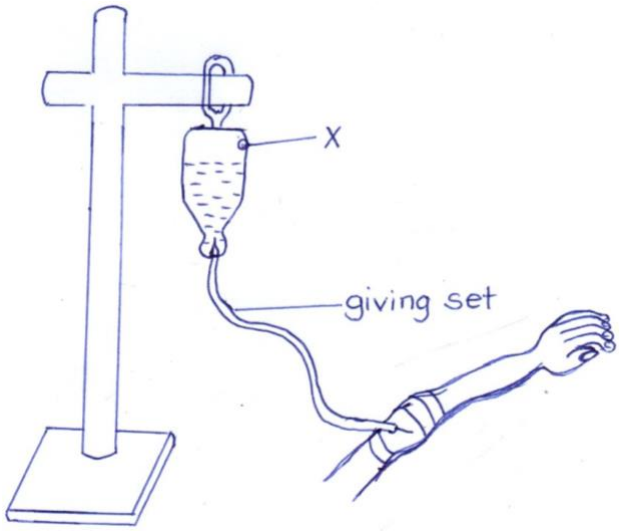

<u>The diagram below shows a health facility. Use it to answer the questions that follow.</u>

a) Give the use of the hole marked with letter X.

_____

b) What general name is given to the health facility shown in the diagram above?

_____

c) Why is Aspirin regarded as an essential drug?

_____

d) State one reason for prescribing the drugs.

_____

47. a) What is fever?

_____

_____

b) Name one cause of fever.

_____

c) Why should a convulsing person be put hard materials in the mouth?

_____

d) State the first aid for fever.

_____

48. a) State one natural non-living resource that is commonly used for agriculture.

_____

b) Why should the government of Uganda encourage use of sustainable methods of harvesting resources?

_____

c) State one the Rs recommended in waste management.

_____

49.

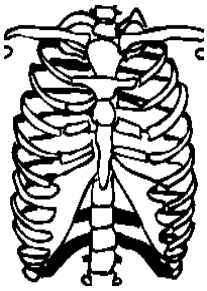

<u>The diagram shows part of the human skeleton.</u>

a) Which part of the skeleton is shown in the diagram?

_____

b) Name one body organ which is protected by the above part of the skeleton.

_____

c) Which mineral should be given to a person who has had a fracture to help him heal faster?

_____

d) Which type of cells are usually produced by the bone marrows?

_____

50. a) In the space below, draw a garden tool used to dig in a stony ground.

b) State two ways of maintaining garden tools in a good working condition.

i. _____

ii. _____

c) State one danger that can result from the misuse of a garden tool.

_____

51.

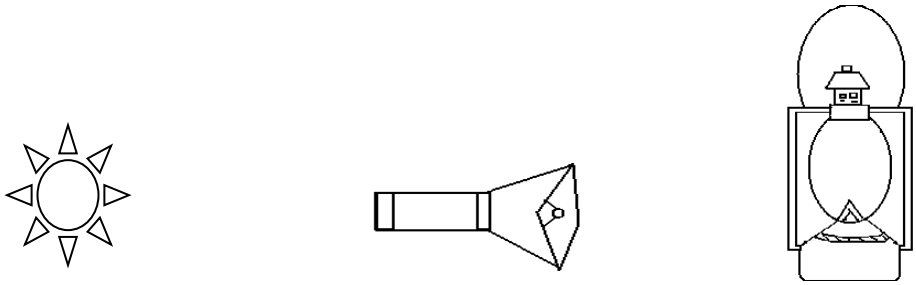

<u>The diagram below shows sources of light.</u>

A **B** **C**

a) Which two sources can be grouped together?

_____

b) Give a reason for your answer.

_____

_____

c) How is the continuous of source C dangerous to human health?

_____

d) State the source of energy used to produced light in B.

_____

52. a) What is wind?

_____

_____

b) How is the blowing of the wind important in rain distribution?

_____

c) State one danger of wind in the environment.

_____

d) How can we protect our homes from the dangers of wind?

_____

53. a) What is a solution?

_____

_____

b) Name one example of a solution.

_____

c) Which solution is commonly used in the treatment of diarrhea diseases?

_____

d) How can we identify a saturated solution?

_____

54. a) What are warm blooded animals?

_____

_____

b) State one group of vertebrates which is worm blooded.

_____

c) How do the human beings help to maintain their body temperature during hot weather?

_____

d) Of what importance is the fur on mammals' bodies?

_____

55. a) What is an electric circuit?

_____

_____

b) State one cause of short circuit.

_____

c) Mention one danger that can be used by electricity at home.

_____

d) State one way we can protect ourselves from the dangers caused by electricity.

_____

***** GOD FEARING IS THE SOURCE OF WISDOM *****